Missing numbers

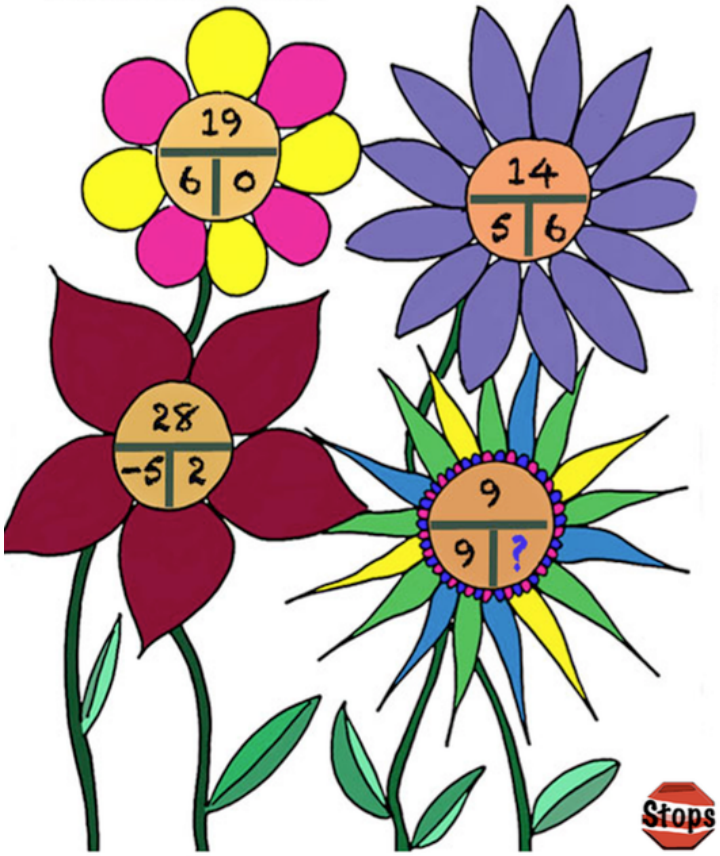

There is a relationship between the three numbers in each circle.
What is the missing number?

E4_P1

© Stopsproblemsolving UK 2014

Missing numbers

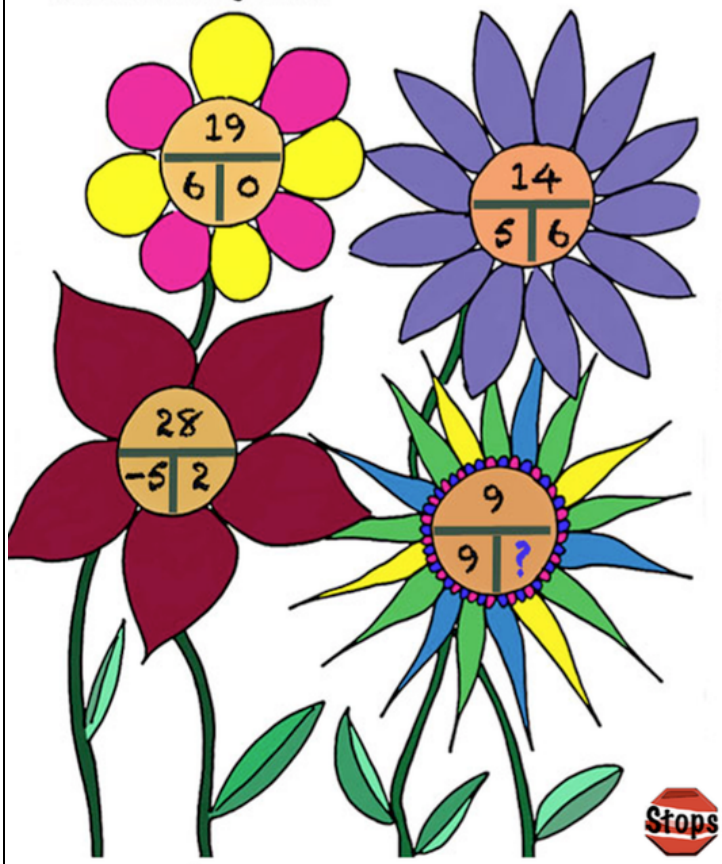

There is a relationship between the three numbers in each circle.
What is the missing number?

E4_P1

© Stopsproblemsolving UK 2014

Missing numbers

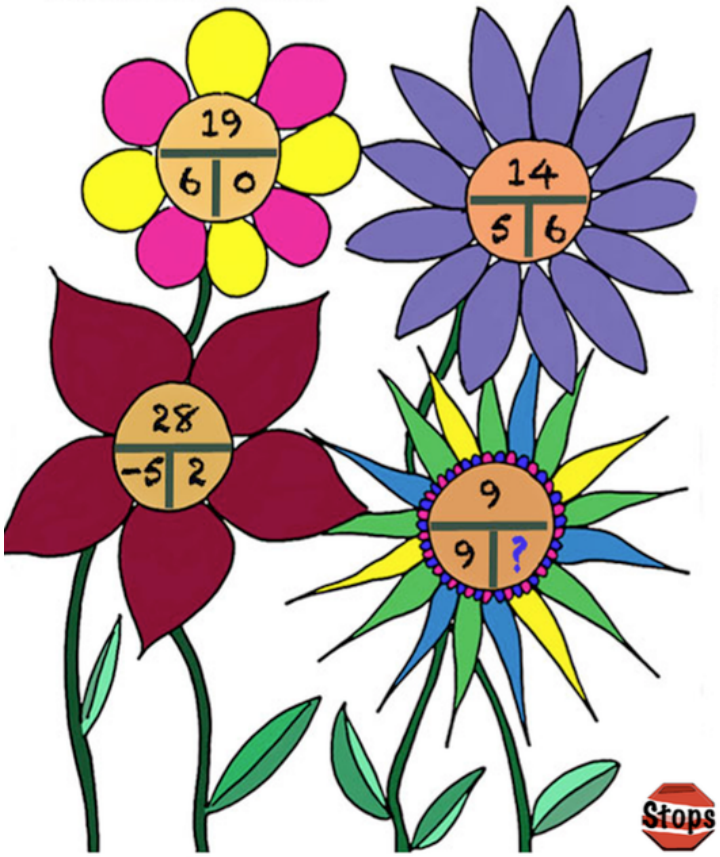

There is a relationship between the three numbers in each circle.
What is the missing number?

E4_P1

© Stopsproblemsolving UK 2014

Missing numbers

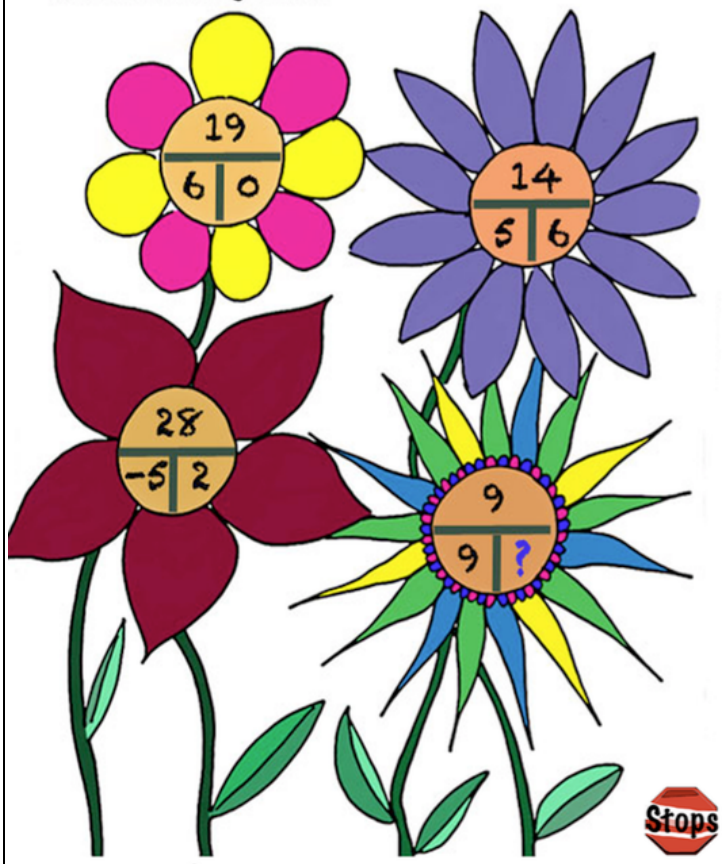

There is a relationship between the three numbers in each circle.
What is the missing number?

E4_P1

© Stopsproblemsolving UK 2014