Fun shape puzzle

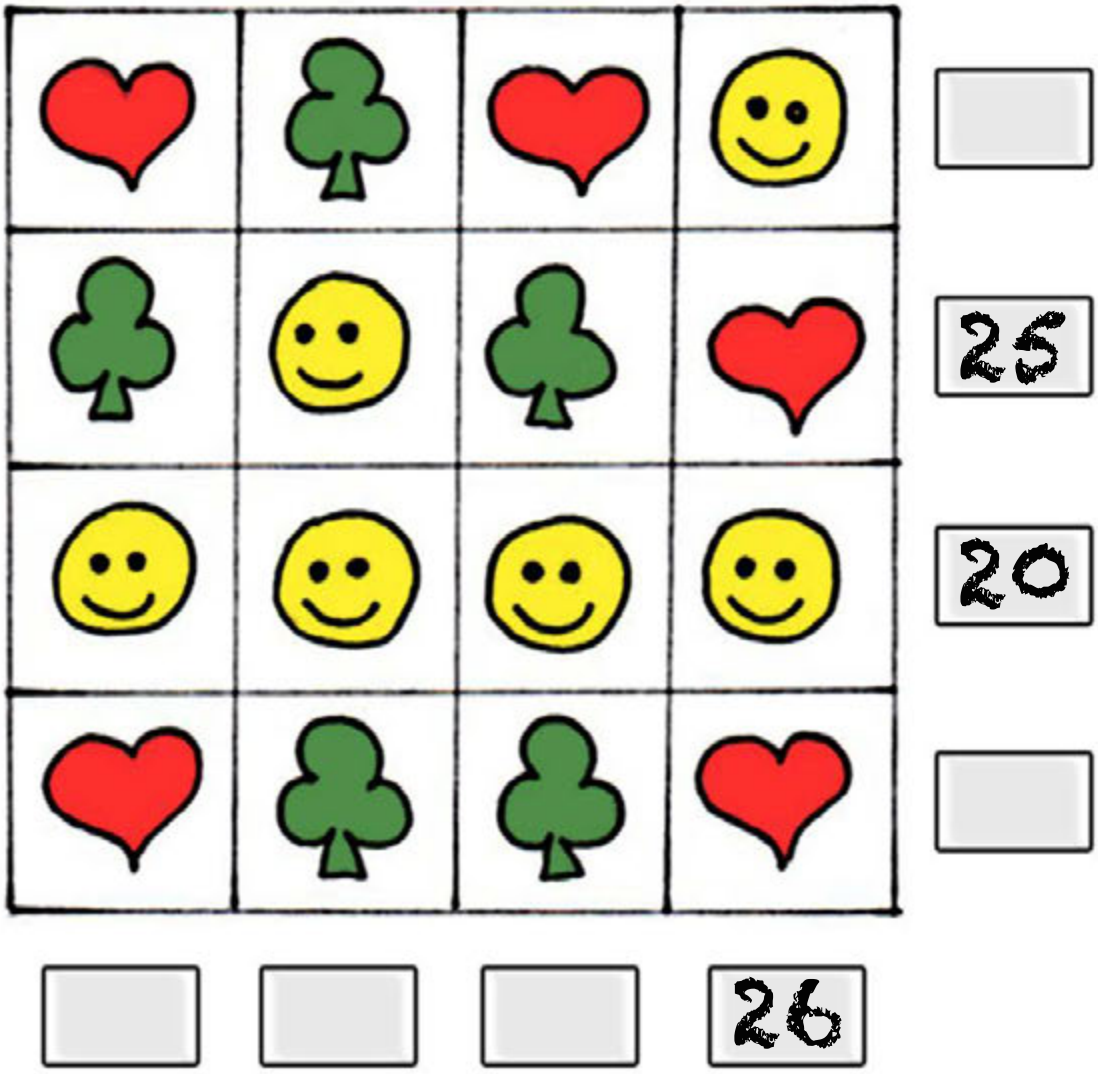

Each shape stands for a number.
The numbers shown are the total of four numbers in a row or column.
Can you find the remaining totals?

© Stopsproblemsolving UK 2016