AB planes, BA planes

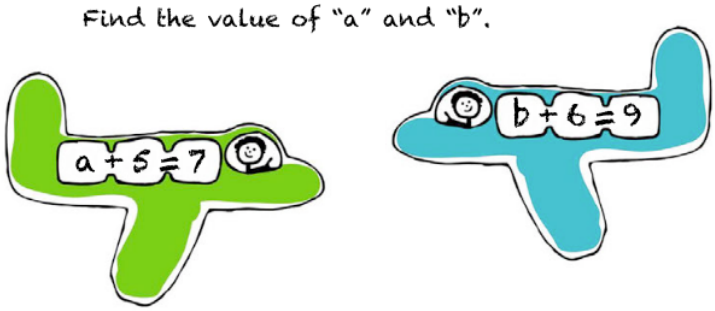

Find the value of "a" and "b".

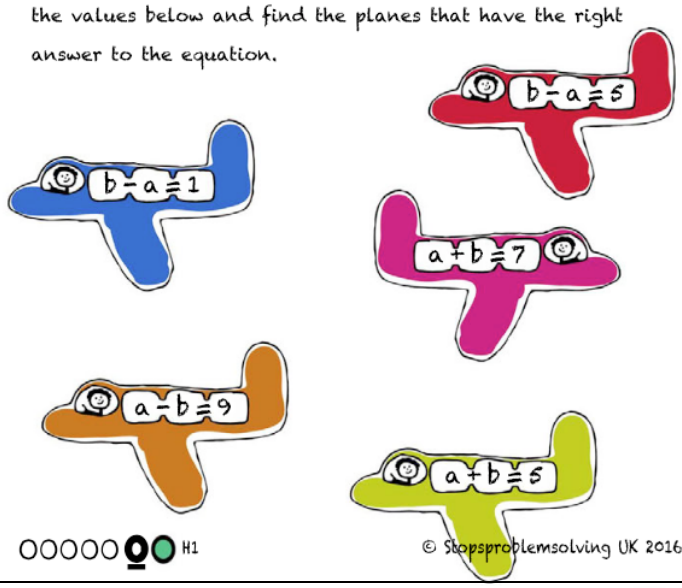

Once you know the values "a" and "b" from above, replace the values below and find the planes that have the right answer to the equation.

H1

© Stopsproblemsolving UK 2016

AB planes, BA planes

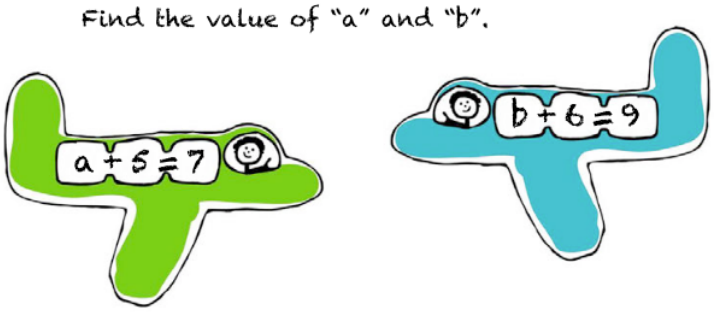

Find the value of "a" and "b".

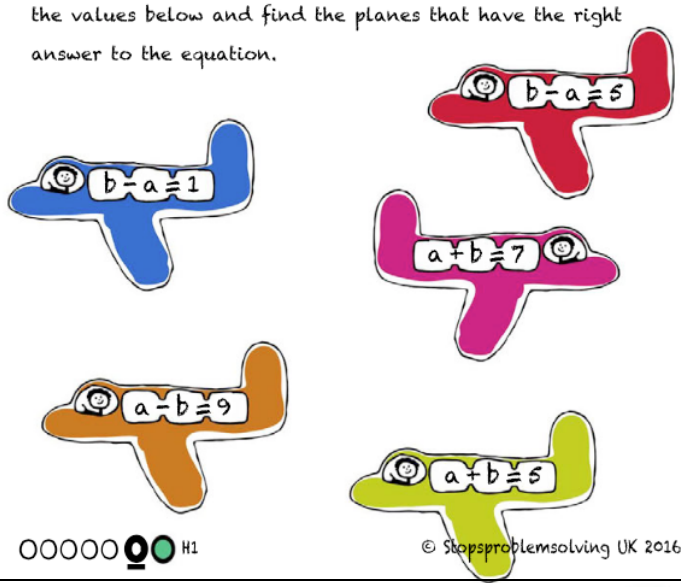

Once you know the values "a" and "b" from above, replace the values below and find the planes that have the right answer to the equation.

H1

© Stopsproblemsolving UK 2016

AB planes, BA planes

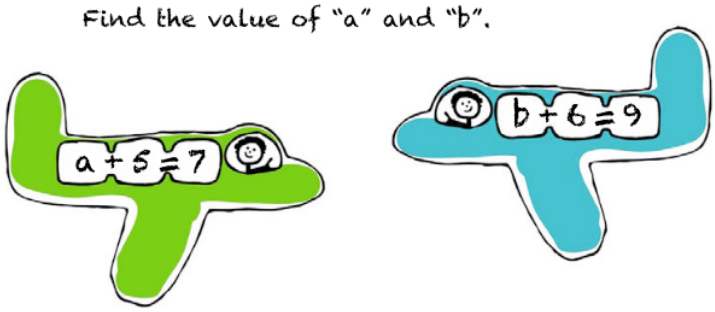

Find the value of "a" and "b".

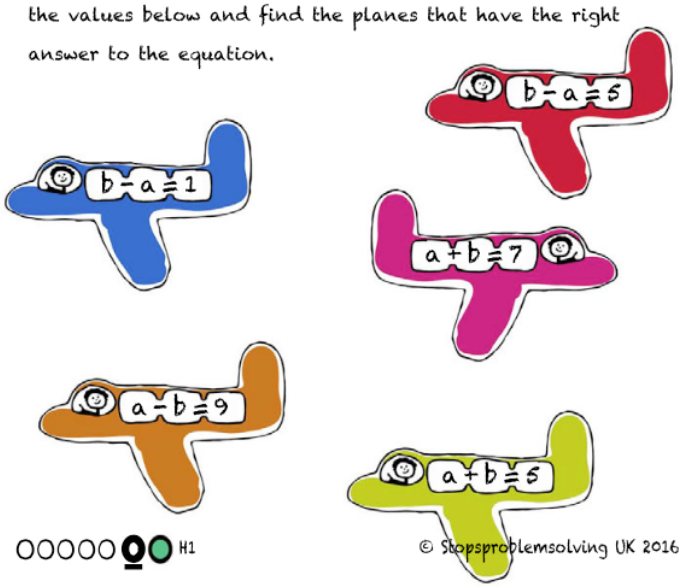

Once you know the values "a" and "b" from above, replace the values below and find the planes that have the right answer to the equation.

H1

© Stopsproblemsolving UK 2016

AB planes, BA planes

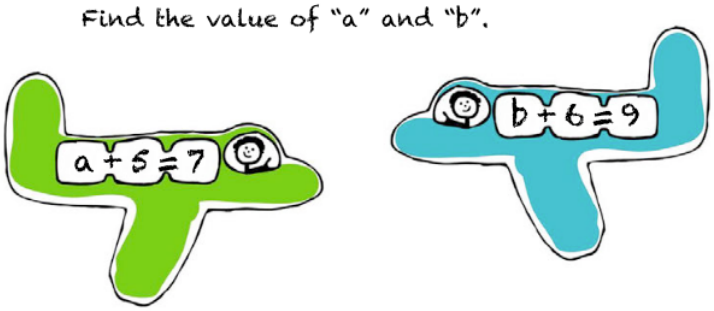

Find the value of "a" and "b".

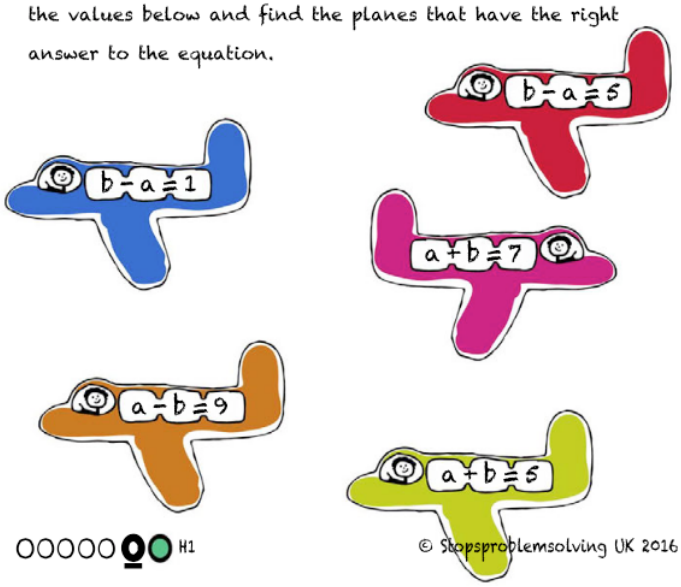

Once you know the values "a" and "b" from above, replace the values below and find the planes that have the right answer to the equation.

H1

© Stopsproblemsolving UK 2016